NAME: _____ DATE: _____

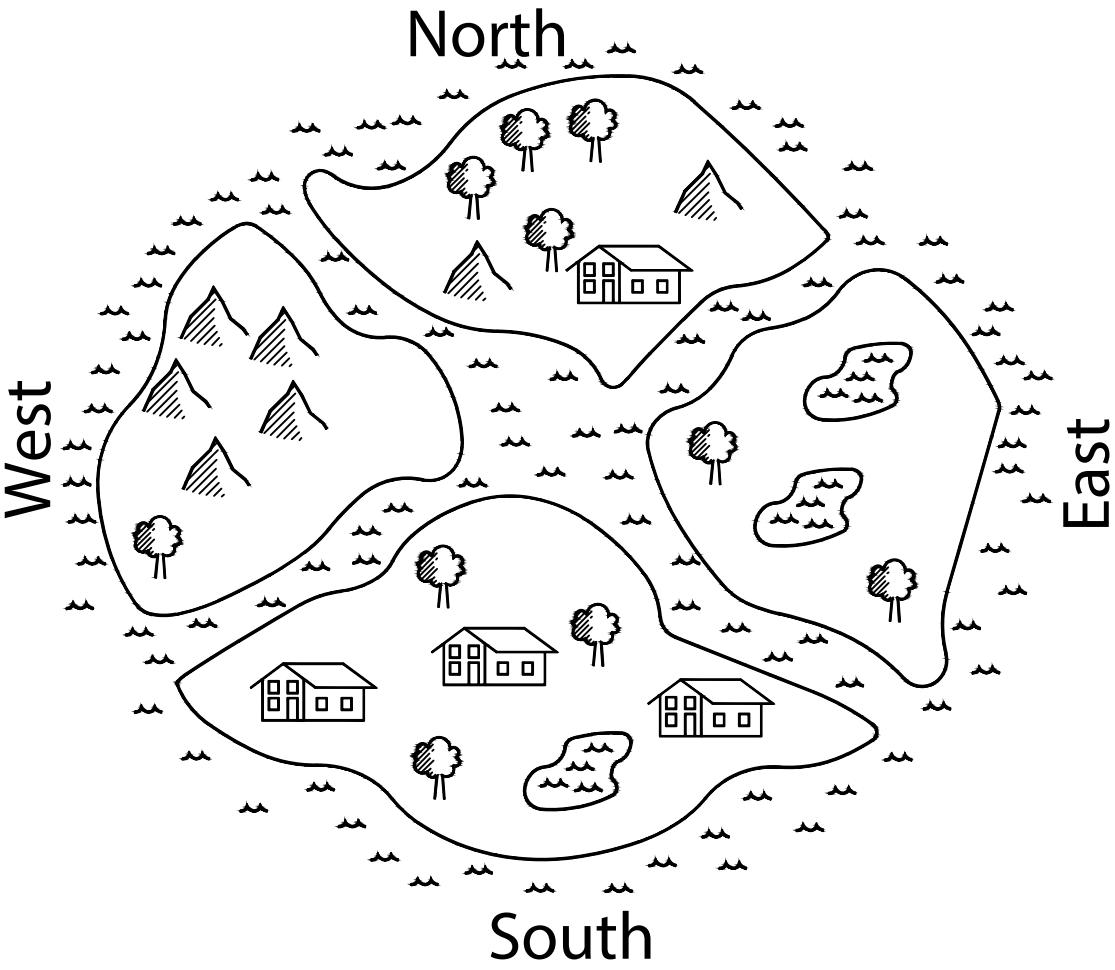

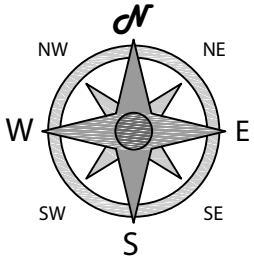

LEGEND:

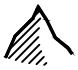 Mountain

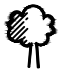 Tree

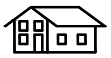 House

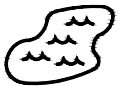 Lake

READ A MAP:

Draw a 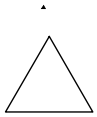 around the trees in the north: 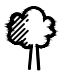 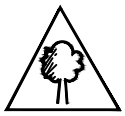

How many trees are there in the north? There are _____ trees.

Draw a 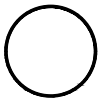 around the mountains in the west: 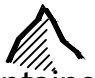 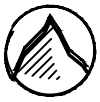

How many mountains are in the west? There are _____ mountains.

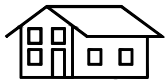

Color the houses in the south red.

How many houses are are in the south? There are _____ houses.

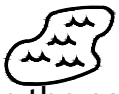

Color the lakes in the east blue.

How many lakes are in the east? There are _____ lakes.

© The Learning Patio - Dos Idiomas