Which is the shortest route from the school to the fire station?

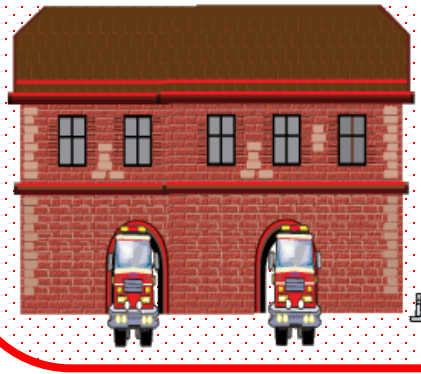

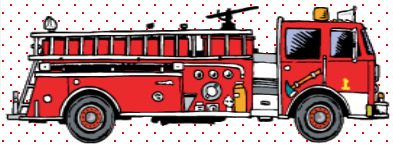

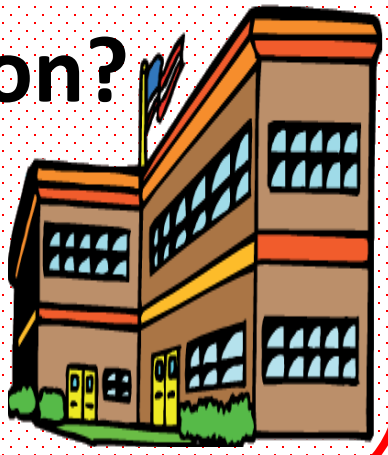

©Bilingual Planet

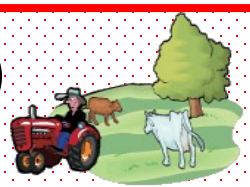

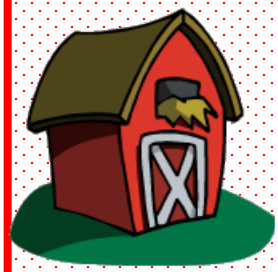

Which is the shortest route from the farm to the fire station?

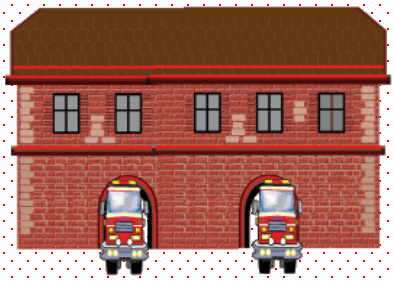

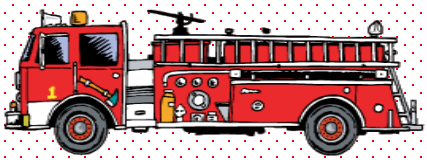

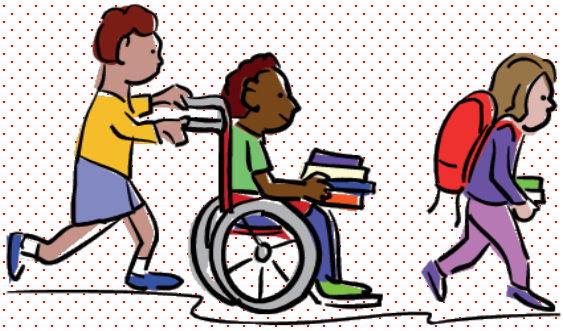

How do you walk from the neighborhood to school?

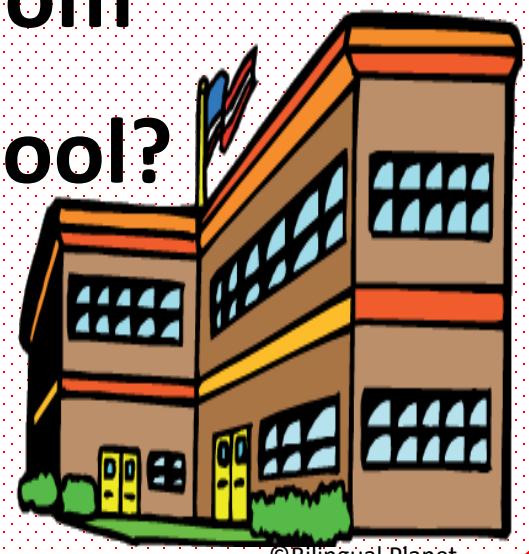

©Bilingual Planet