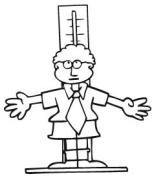

Nombre _____

Vamos a medir

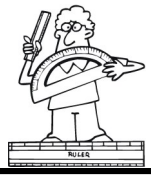

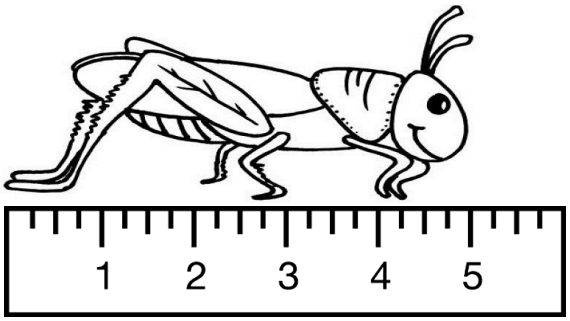

1.

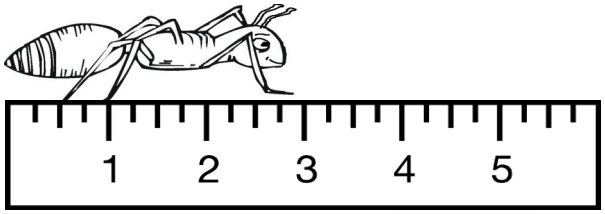

saltamontes

_____ pulgadas

2.

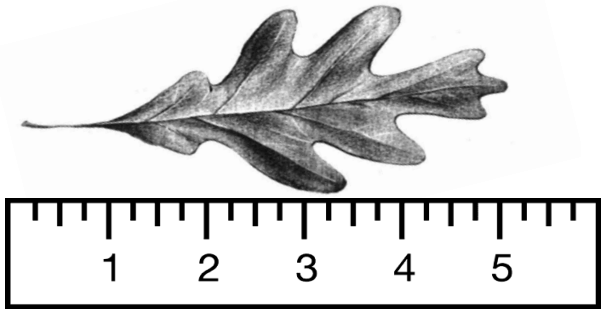

hormiga

_____ pulgadas

3.

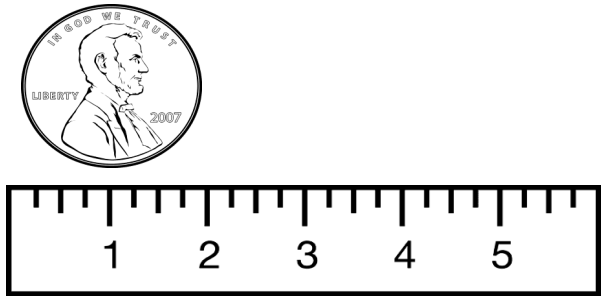

hoja

_____ pulgadas

4.

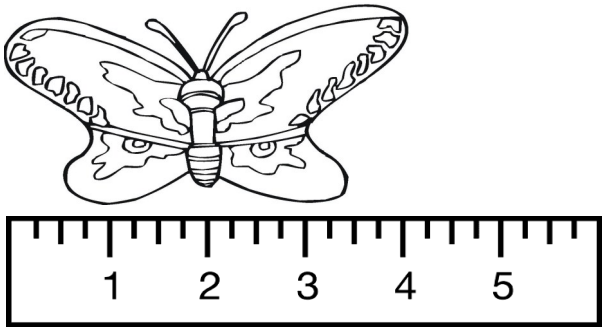

centavo

_____ pulgadas

5. mariposa

_____ pulgadas

© 2012 thelearningpatio.com